Mobius Math Academy Name:_____

Math worksheet on *'Volume of a Rectangular Prism - Count Blocks (Level 1)'*. Part of a broader unit on *'Geometry - Volume of 3D Shapes - Intro'*

Learn online:

app.mobius.academy/math/units/geometry_volume_basic_shapes_intro/

1

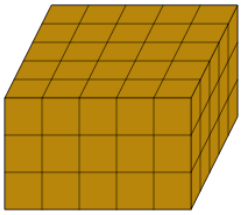

How many blocks make up this 5x5x3 Rectangular Prism?

a	b	c
54	75	96
d	**e**	**f**
33	40	103

2

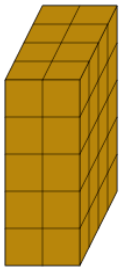

How many blocks make up this 2x4x5 Rectangular Prism?

a	b	c
20	16	60
d	**e**	**f**
40	36	44

3

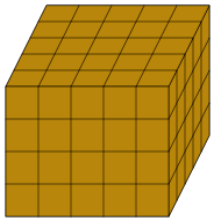

How many blocks make up this 5x5x4 Rectangular Prism?

a	b	c
180	20	120
d	**e**	**f**
150	70	100

4

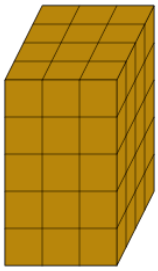

How many blocks make up this 3x4x5 Rectangular Prism?

a	b	c
66	48	60
d	**e**	**f**
54	6	108

5

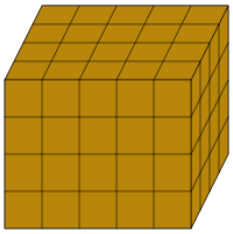

How many blocks make up this 5x4x4 Rectangular Prism?

a	b	c
136	88	56
d	**e**	**f**
8	80	120

6

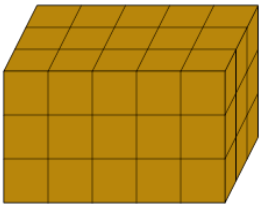

How many blocks make up this 5x3x3 Rectangular Prism?

a	b	c
29	5	33
d	**e**	**f**
61	45	49

7

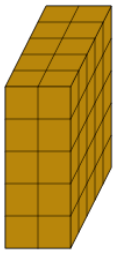

How many blocks make up this 2x5x5 Rectangular Prism?

a	b	c
90	50	45
d	**e**	**f**
25	65	20